Revision of Money

Worksheet 10·1

1. a How many 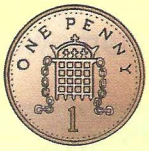 are in 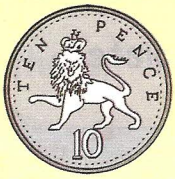 ?

b How many 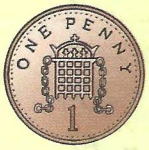 are in 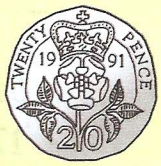 ?

c How many 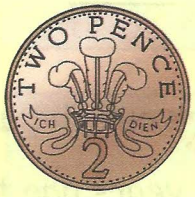 are in 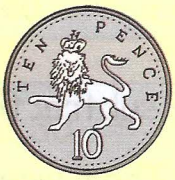 ?

d How many 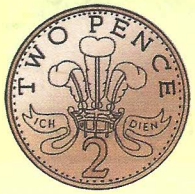 are in 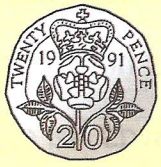 ?

e How many 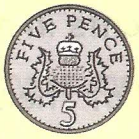 are in 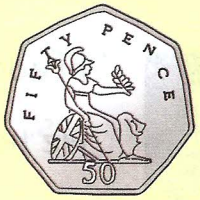 ?

2. How many **1p** coins can I get for :-

a 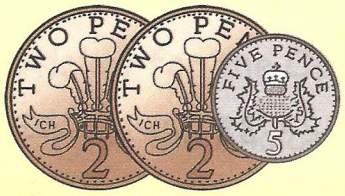

b 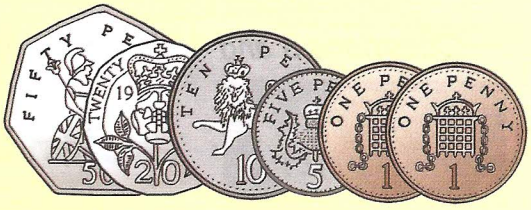

3. How many **2p** coins can I get for :-

a 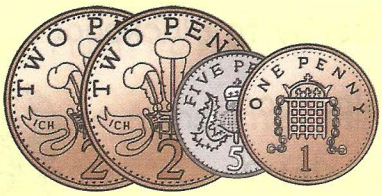

b 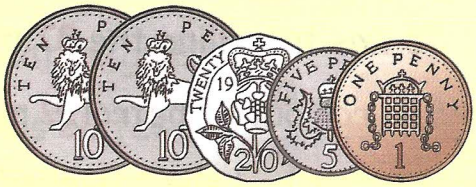