Stamp collecting

You have these stamps in your pocket.

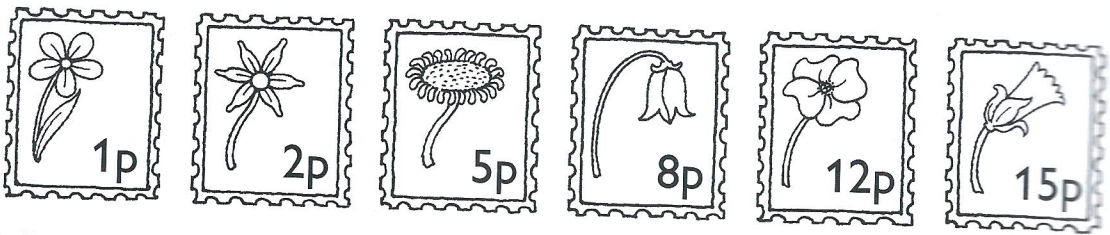

- **Which stamps should you use for each parcel?**
  You can use each stamp only once.

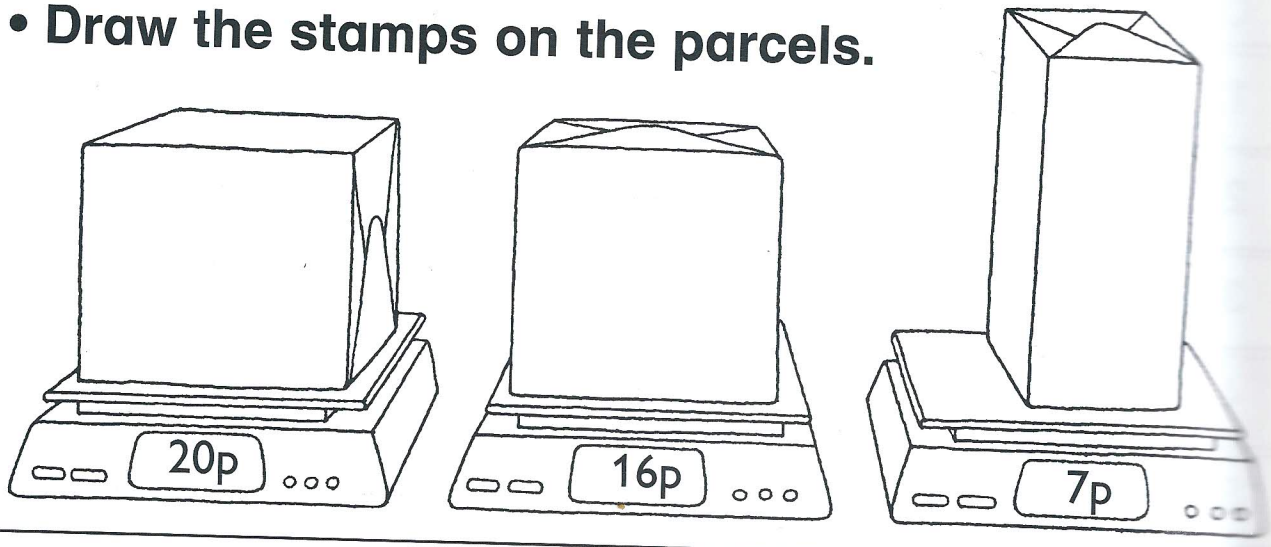

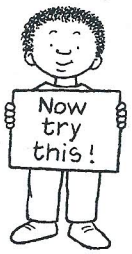

- **Draw the stamps on the parcels.**

You can buy any number of these stamps.

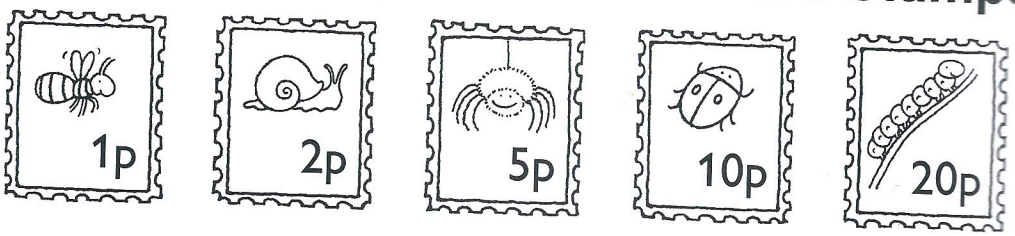

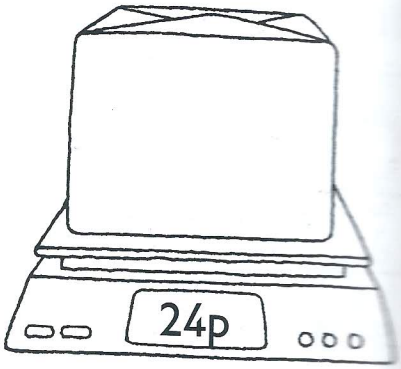

- **Which stamps could you use for this parcel?**
- **Write as many different ways as you can.**

Example:
1p + 1p + 1p + 1p + 20p

Teachers' note This sheet can be used in conjunction with the next to provide differentiation in the main part of the lesson.

Developing Numeracy
Solving Problems Year 2
© A & C Black