Terrific totals

• **Write the total of the coins in each purse.**

1. 50p, 10p, 5p — 65p

2. £1, 20p, 5p — _____

3. £2, £2, 1p — _____

4. 10p, £1, 20p, 1p — _____

5. 50p, 1p, 50p — _____

6. 20p, 20p, 1p, 1p, 20p — _____

7. 5p, £1, 2p, 20p, 1p — _____

8.

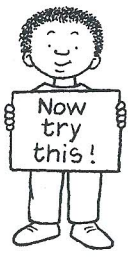

50p, £1, 20p, 5p, £2 — _____

• **Five coins have a total of** 67p.

<u>None</u> of the coins is a 50p coin.

• **Draw the five coins.**

Teachers' note Further coins could be drawn in the purses to create more complex questions. Provide real or plastic coins to enable the children to work practically.

Developing Numeracy
Solving Problems Year 2
© A & C Black